Calculate and Compare the Area of Rectangles

Aim: I can calculate and compare the area of rectangles.

Here are the sizes of 6 Premier League club football pitches. Calculate the area of each pitch and write them in order from smallest to largest, using number 1 as the smallest and 6 as the largest.

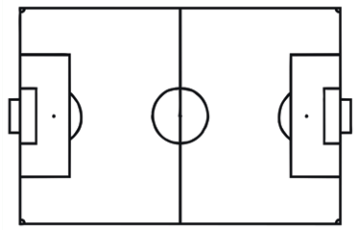

Arsenal

114yd

74yd

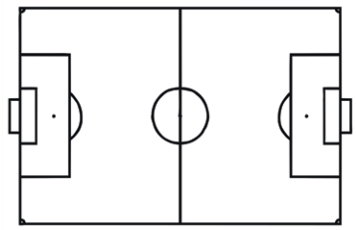

Chelsea

110yd

75yd

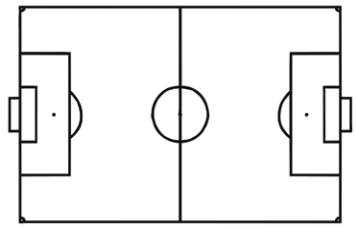

Liverpool

110yd

74yd

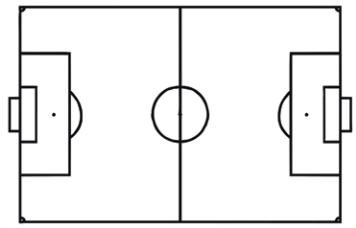

Manchester United

115yd

74yd

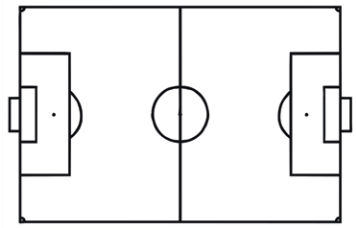

Manchester City

114yd

78yd

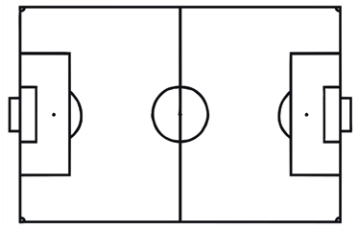

Tottenham Hotspur

110yd

73yd